Name: _____

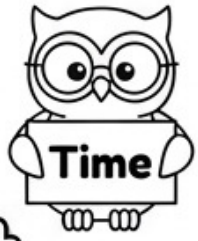

Telling Time — O'Clock and Half Past

Draw the hands on the clock. Write the time.

1.

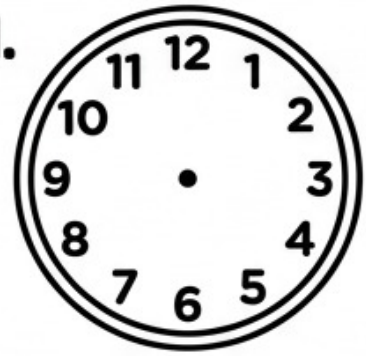

1:00

2.

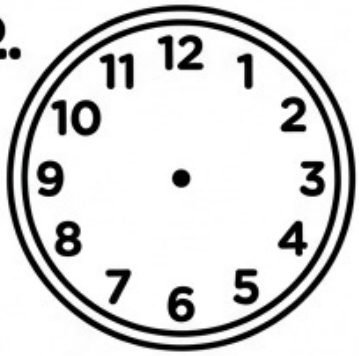

3:00

3.

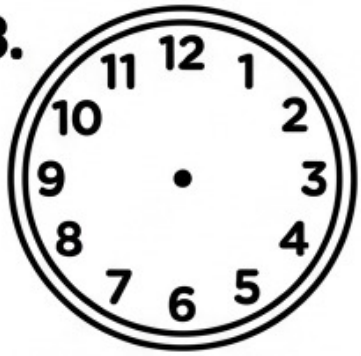

6:00

4.

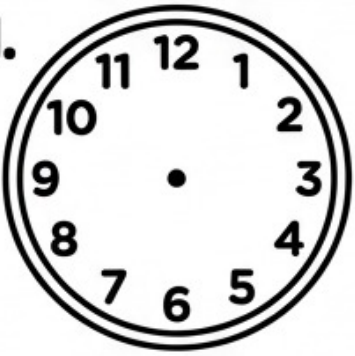

9:00

5.

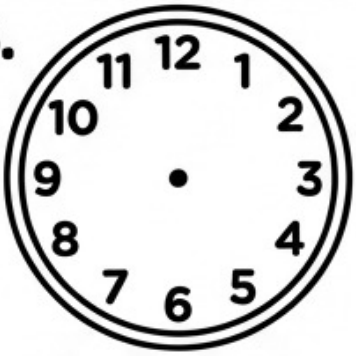

12:00

6.

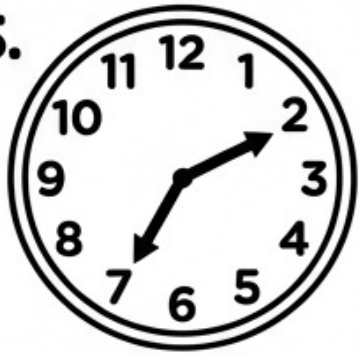

7.

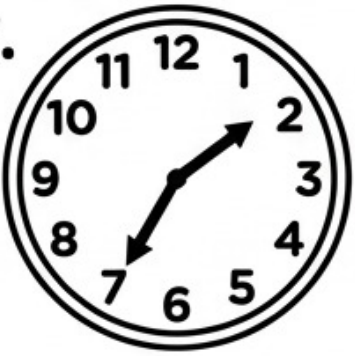

8.

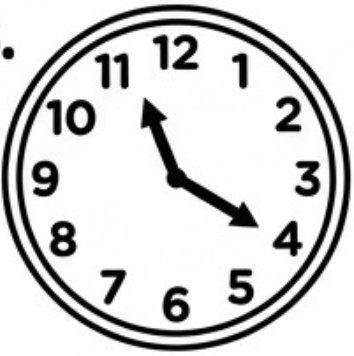

9.

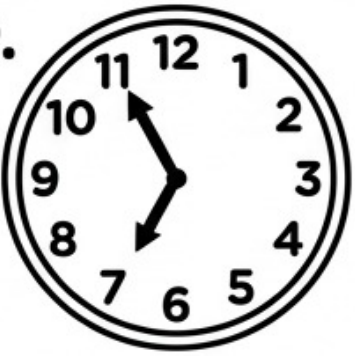