Name: _____

Subtraction – Cross Out and Solve

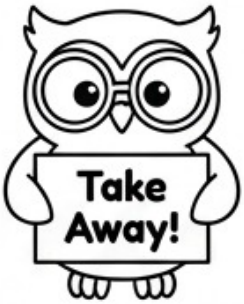

Cross out the pictures. Write the subtraction sentence.

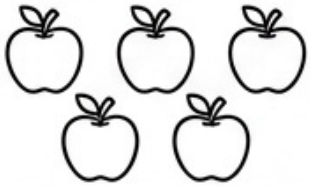

– 2 = ☐

_____ – _____ = _____

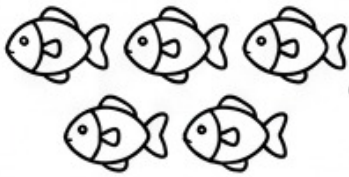

– 3 = ☐

_____ – _____ = _____

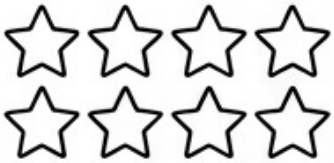

– 5 = ☐

_____ – _____ = _____

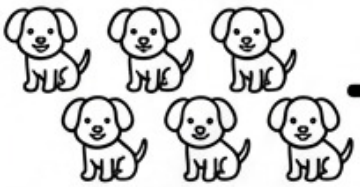

– 4 = ☐

_____ – _____ = _____

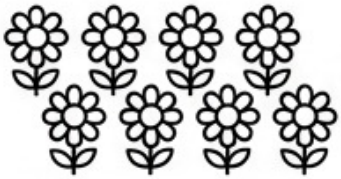

– 6 = ☐

_____ – _____ = _____

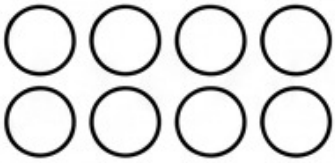

– 4 = ☐

_____ – _____ = _____

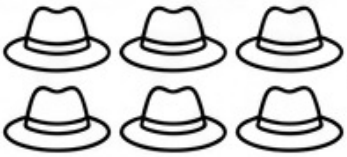

– 1 = ☐

_____ – _____ = _____

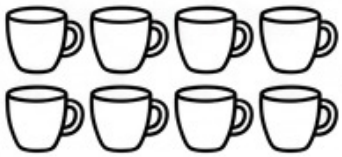

– 3 = ☐

_____ – _____ = _____